サイコロ計算③

日付：　　年　　月　　日

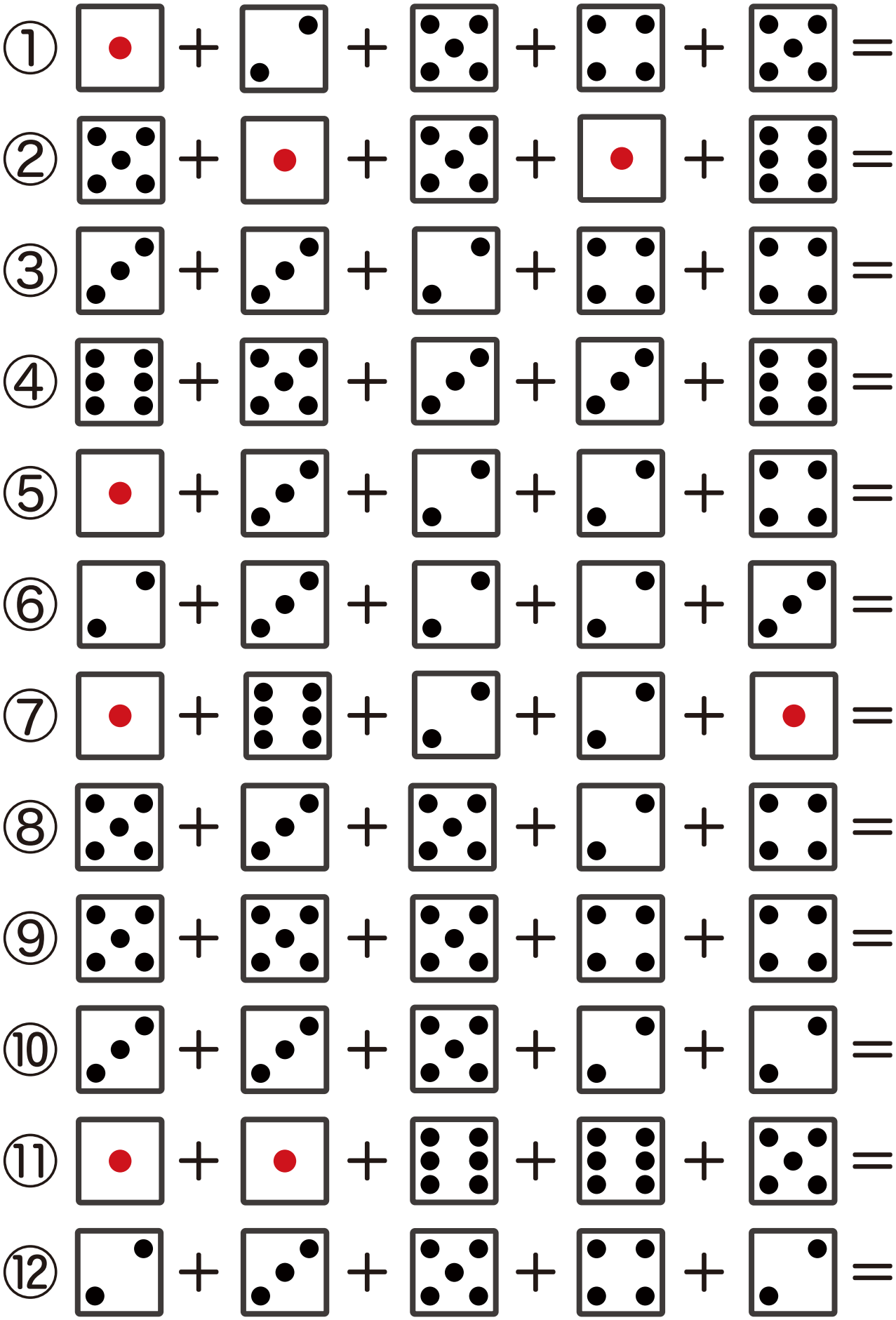

■サイコロの数字を計算してみましょう。